Bal Bharati
PUBLIC SCHOOL
Sector-21, Noida, G.B. Nagar

# WINTER BREAK

## CLASS 1
## 2023-24

## FUN-LEARNING WORKSHEETS

Bal Bharati
PUBLIC SCHOOL
Sector-21, Noida, G.B. Nagar

Dear Parents,

In continuation to the fun learning activities it's time to recapitulate what we have learnt in our class.

Following are the worksheets which are based on the topic which are already done.

1. ENGLISH -A Mini fair
2. हिंदी - वर्ग पहेली
3. MATHS- Abacus
4. Tables 2-5
5. Cursive Practice

All worksheets are to be completed in Holiday Homework notebook by writing only the answers.

Holiday homework notebook to be submitted on 15-01-24

Bal Bharati PUBLIC SCHOOL
Sector-21, Noida, G.B. Nagar

# A MINI FAIR

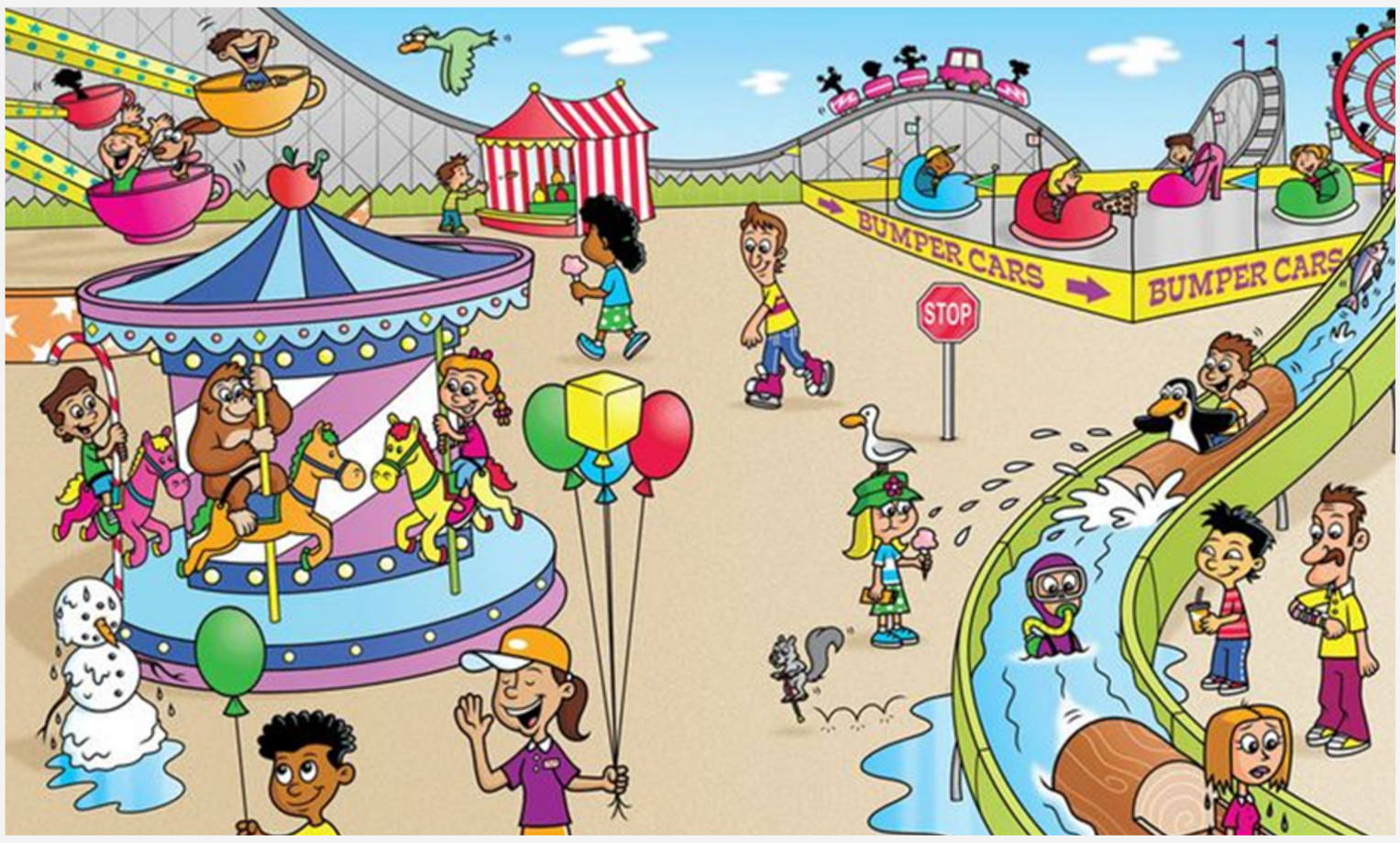


**Q-1. Look at the picture and complete the given sentences using the help box.**

**ice-cream fair rides swings**
**four girl flying one**

1. **This is a scene of a _____.**
2. **Some children are enjoying the _____ while some are playing on the _____.**
3. **Two girls are eating _____.**
4. **There are _____ bumper cars.**
5. **The boy has _____ balloon.**
6. **One bird is _____ in the sky.**
7. **_____ is standing near the water ride.**

Bal Bharati PUBLIC SCHOOL
Sector-21, Noida, G.B. Nagar

# वर्ग पहेली

## Q 2. रंगों के नाम खोजें और गोला लगायें

दिशा संकेत : → ↓ ↘ ↙

| | | | | | | |
|---|---|---|---|---|---|---|
| गे | जा | फि | रो | ज़ी | बैं | साँ |
| रु | के | मु | धा | ग | व | सु |
| आ | स | मा | नी | ला | ल | न |
| ना | रि | स | ले | टी | भू | ह |
| रं | या | फे | खा | पी | का | रा |
| गी | • | द | की | गु | ला | बी |

Bal Bharati PUBLIC SCHOOL
Sector-21, Noida, G.B. Nagar

# ABACUS

**Q 3.**

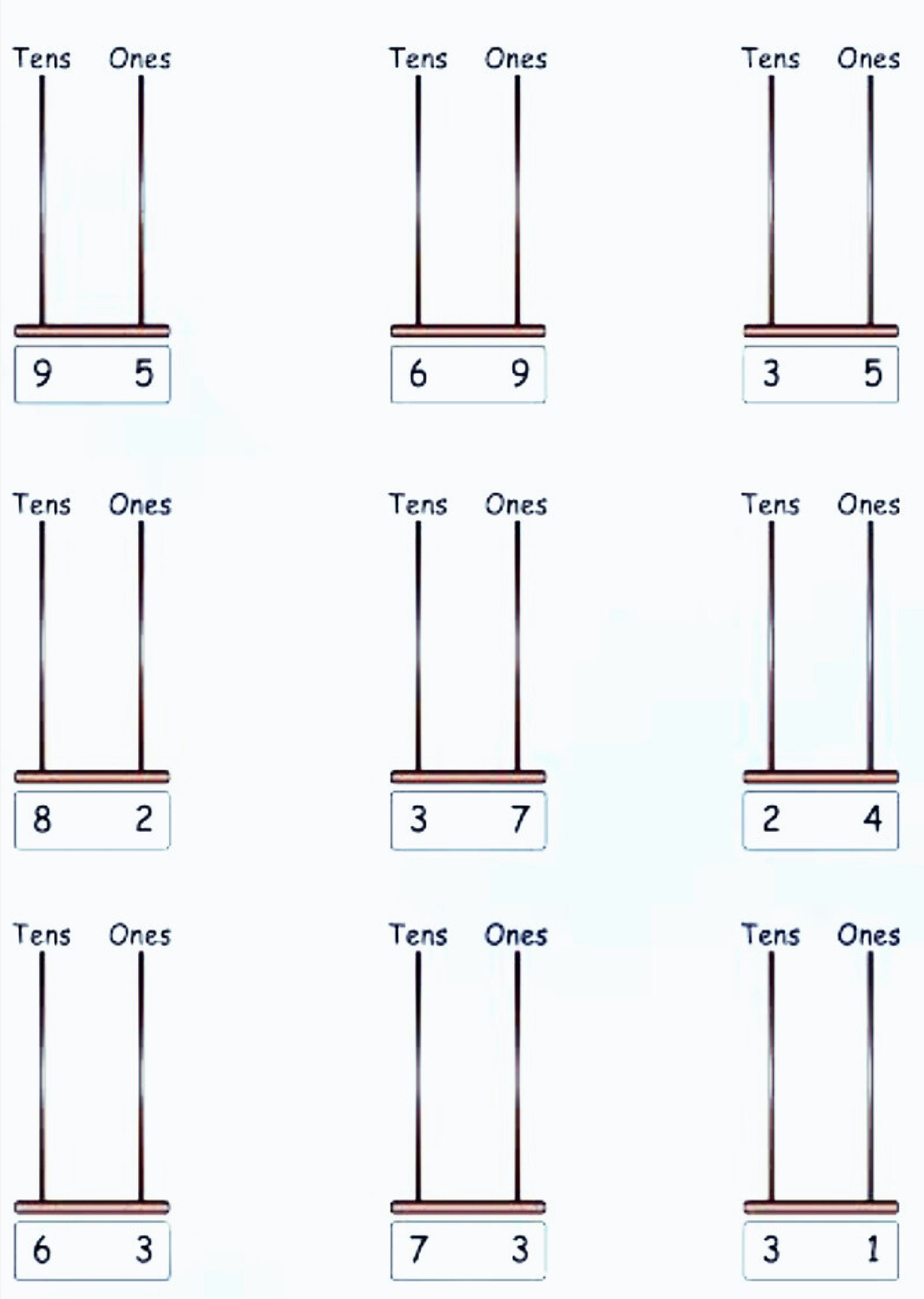

**Draw the beads on the abacus for the given numbers.**

Bal Bharati PUBLIC SCHOOL
Sector-21, Noida, G.B. Nagar

# Tables

## 2 x

2 x 1 = 2
2 x 2 = 4
2 x 3 = 6
2 x 4 = 8
2 x 5 = 10
2 x 6 = 12
2 x 7 = 14
2 x 8 = 16
2 x 9 = 18
2 x 10 = 20
2 x 11 = 22
2 x 12 = 24

## 3 x

3 x 1 = 3
3 x 2 = 6
3 x 3 = 9
3 x 4 = 12
3 x 5 = 15
3 x 6 = 18
3 x 7 = 21
3 x 8 = 24
3 x 9 = 27
3 x 10 = 30
3 x 11 = 33
3 x 12 = 36

## 4 x

4 x 1 = 4
4 x 2 = 8
4 x 3 = 12
4 x 4 = 16
4 x 5 = 20
4 x 6 = 24
4 x 7 = 28
4 x 8 = 32
4 x 9 = 36
4 x 10 = 40
4 x 11 = 44
4 x 12 = 48

## 5 x

5 x 1 = 5
5 x 2 = 10
5 x 3 = 15
5 x 4 = 20
5 x 5 = 25
5 x 6 = 30
5 x 7 = 35
5 x 8 = 40
5 x 9 = 45
5 x 10 = 50
5 x 11 = 55
5 x 12 = 60

Bal Bharati PUBLIC SCHOOL
Sector-21, Noida, G.B. Nagar

# Cursive Practice

a b c d e f g h i

a b c d e f g h i

j k l m n o p q r

j k l m n o p q r

s t u v w x y z

s t u v w x y z

Bal Bharati PUBLIC SCHOOL
Sector-21, Noida, G.B. Nagar

# Cursive Practice

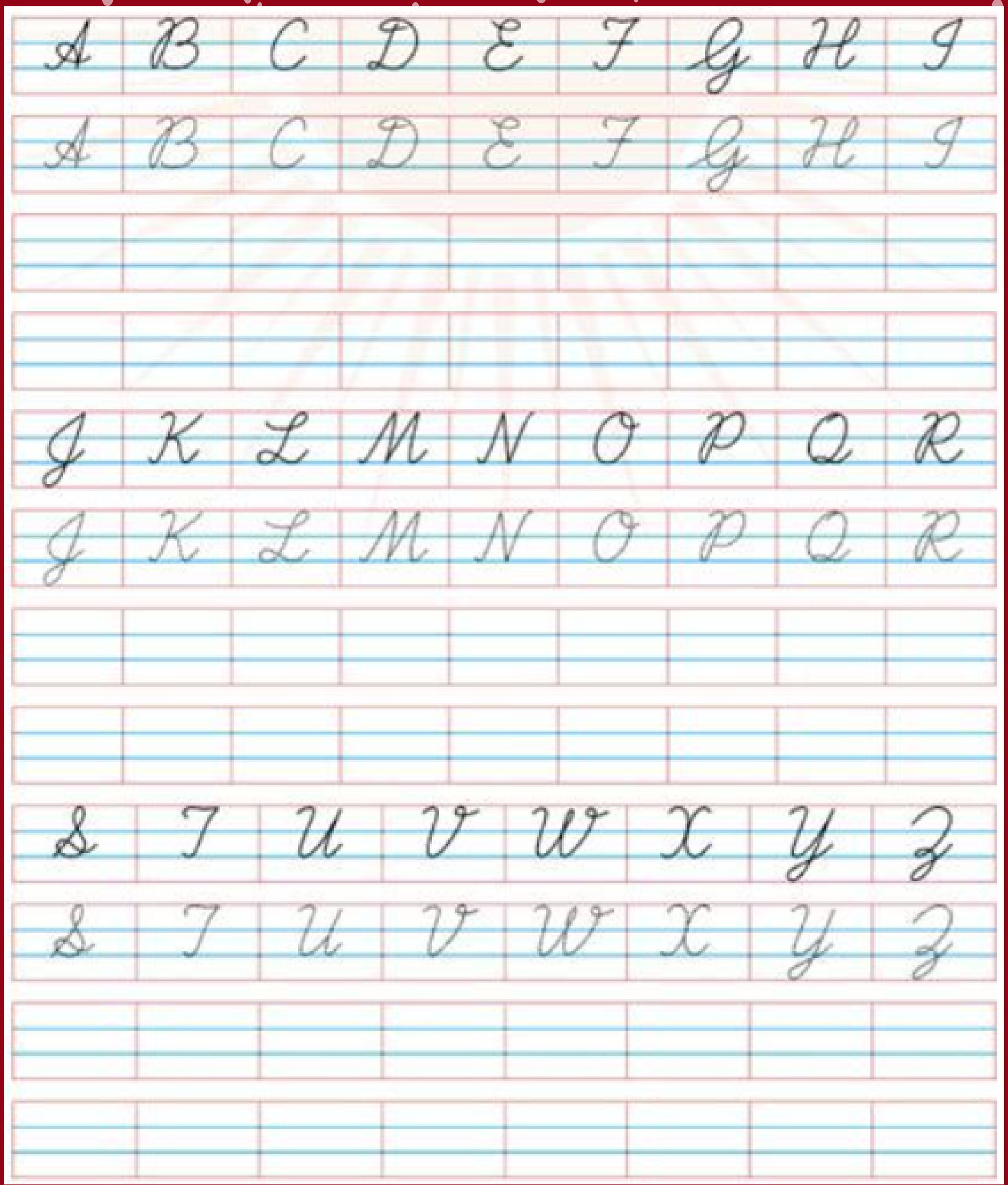

HAVE A HAPPY

& PROSPEROUS

NEW YEAR !!!